WESTERN MUSIC

PAPER 1 (THEORY)

(Maximum Marks: 70)

(Time allowed: Three hours)

*(Candidates are allowed additional 15 minutes for **only** reading the paper. They must NOT start writing during this time.)*

---

*Answer **five** questions in all, choosing **two** questions from Section A, **two** from Section B and **one** from either Section A or B.*
The intended marks for questions or parts of questions are given in brackets [ ].

SECTION A

(Harmony)

Question 1

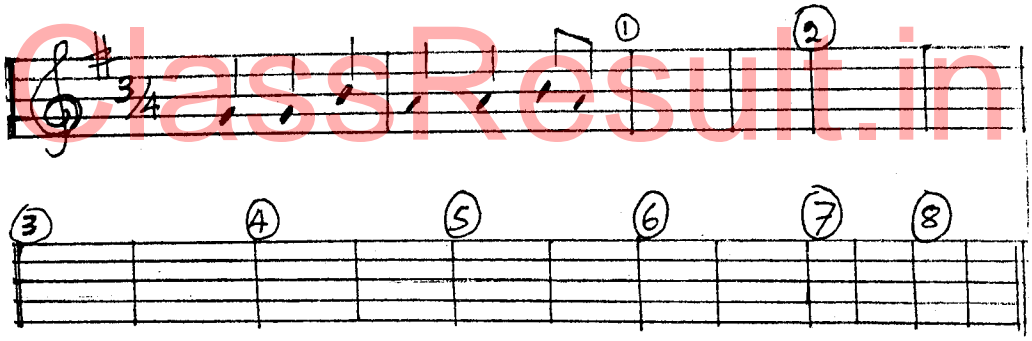

[14]

Either

Complete the following melody on a sheet of manuscript paper according to the pattern given below:

ClassResult.in

Or

Write a tune for the following words. Indicate tempo and expression marks. Every syllable must be written under the note or notes to which it is to be sung.

I HEARD IT

I know a man ain't supposed to cry
Take a good look at these tears in my eyes
Baby, but these tears I can't hold inside
Losing you would end my life you see. (Norman Whitfield)

This paper consists of 5 printed pages and 1 blank page.

© ***Copyright reserved.***

Question 2

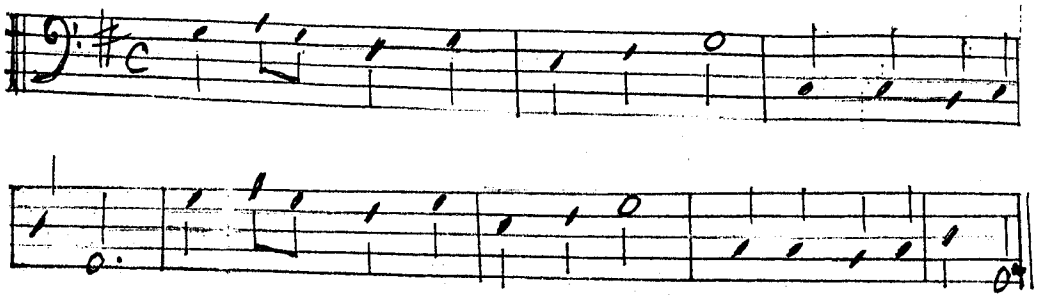

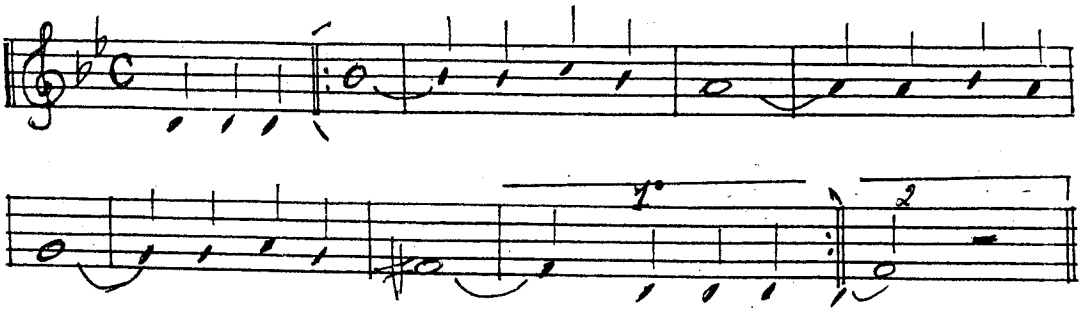

[14]

Either

Add Soprano, Alto and Tenor to the following Bass line on the manuscript paper provided.

Or

Add Alto, Tenor and Bass to the following melody:

Question 3

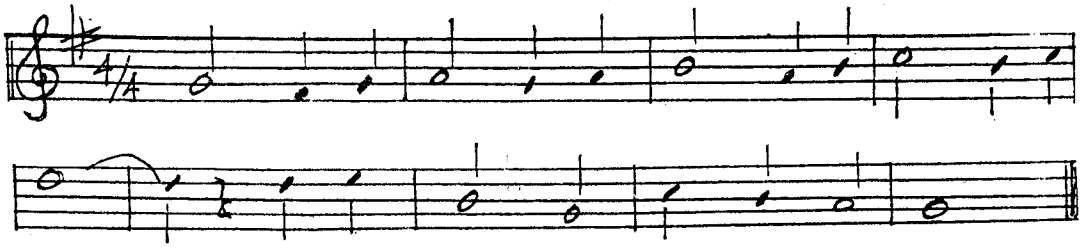

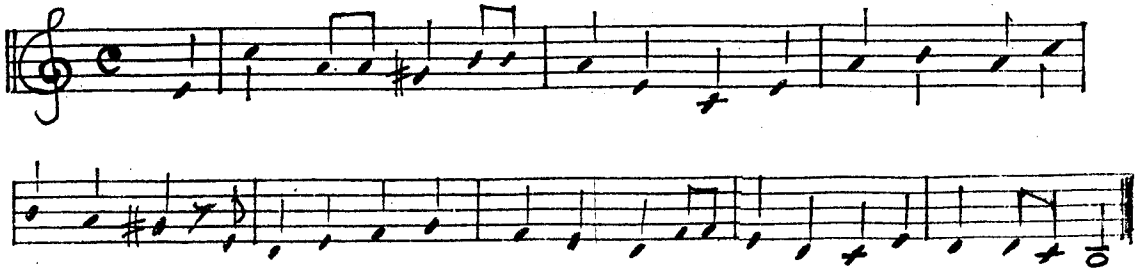

[14]

Two part Harmony.

ClassResult.in

Either

Add a lower part to the following melody:

Or

Add a suitable upper part to the following:

Question 4

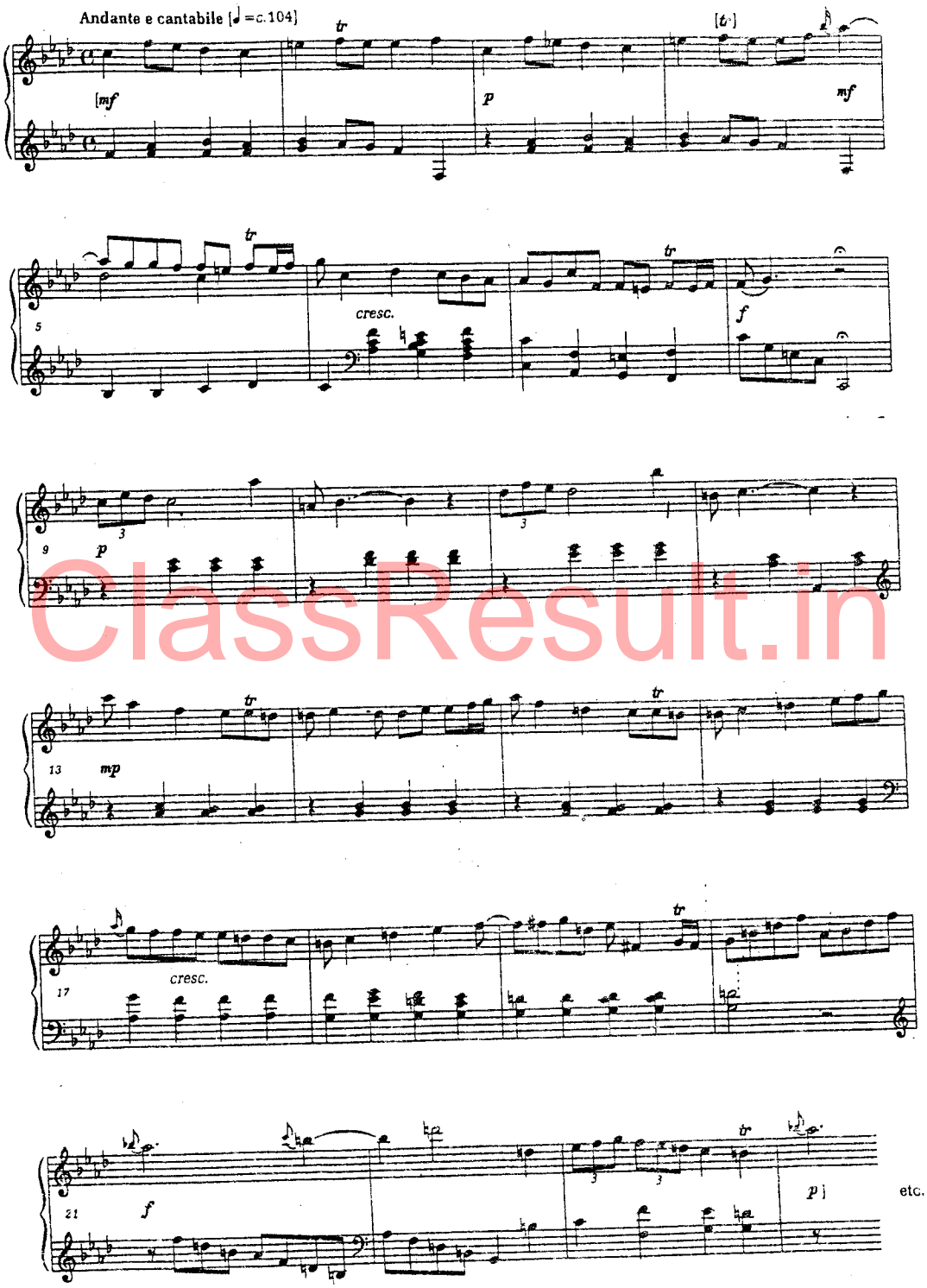

Study the extract given below and answer the questions that follow:
(Keyboard Sonata-Kp.481 by Domenico Scarlatti)

ClassResult.in

(a) Write in full, as you think it should be played, the right-hand part of bar 2 (complete bar) and bar 23 (last beat). **[4]**

bar 2

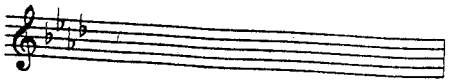

bar 23

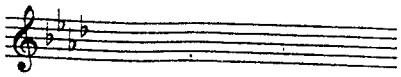

(b) Trace the key structure of the first 16 bars by completing the following statements: **[7]**

The extract starts in the key of _____ with a(n) _____ cadence in that key in bars 7-8. In bar 9 the key is _____ with a decorated _____ cadence in bars _____. Bars 13-14 modulate to the key of _____, and bars 15-16 to the key of _____.

(c) In bar 4 draw a circle round each right-hand note which is unessential to the harmony and give the name of these notes of melodic decoration. **[3]**

SECTION B

Question 5

[14]

Beethoven used the "Sonata Form" in many of his compositions. Explain this form and illustrate it by referring to any one movement of Symphony No. 2 in D major.

ClassResult.in

Question 6

[14]

Explain in detail what do you understand by "Fugue". Analyse and illustrate this form of musical composition from Bach's Prelude and Fugue No. 16 in G minor.

Question 7

[14]

Write a short essay on Schubert's "Earl Konig" bringing out the following facets of the work:

(a) A summary of the story.

(b) The characters in the song.

(c) The accompaniment.

(d) The challenging nature of the work.

Question 8

[14]

What is meant by "cyclic form"? With close reference to the Sonata for Violin and Piano in A major by Caesar Frank, bring out the characteristics of this form and how it was used in the Sonata by Frank.

Question 9 **[14]**

What are the instruments for which Beethoven wrote his Symphony No. 2 in D major? Describe the second movement "Largetto" and explain the influence of "folk music" in this section of the symphony.

Question 10 **[14]**

Write short essays on *any two* of the following composers:

(a) Beethoven

(b) Bach

(c) Schubert

(d) Caesar Frank

ClassResult.in